Rectangles - Same Area & Different Perimeter

Name:

Solve each problem.

1)

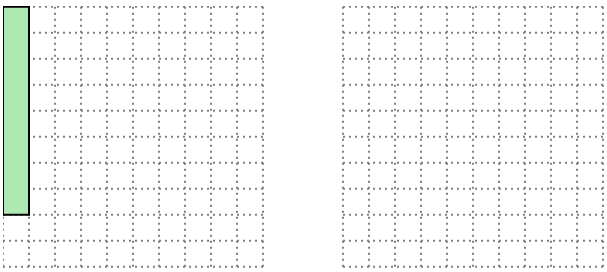

The rectangle below has the dimensions 1×8. Create a rectangle with the same area, but a different perimeter.

2)

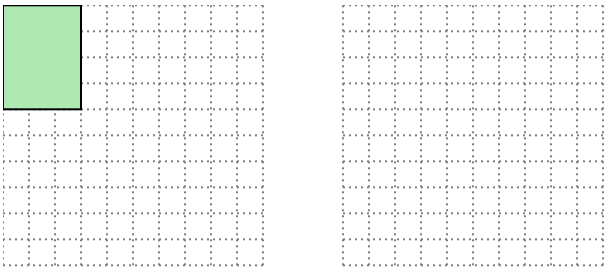

The rectangle below has the dimensions 3×4. Create a rectangle with the same area, but a different perimeter.

3)

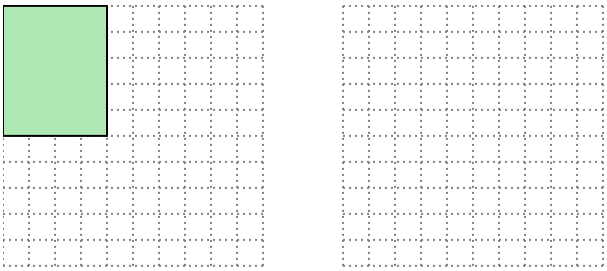

The rectangle below has the dimensions 4×5. Create a rectangle with the same area, but a different perimeter.

4)

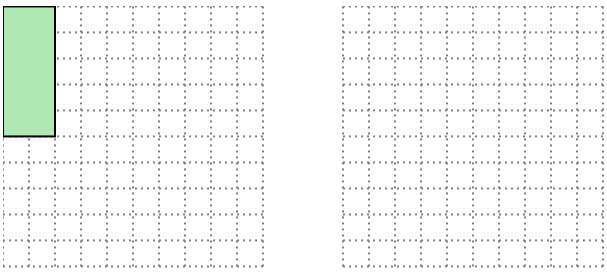

The rectangle below has the dimensions 2×5. Create a rectangle with the same area, but a different perimeter.

5)

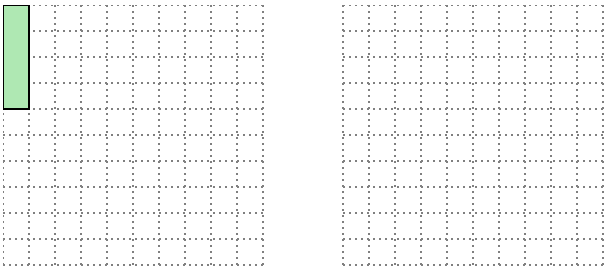

The rectangle below has the dimensions 1×4. Create a rectangle with the same area, but a different perimeter.

Answers

1. _____
2. _____
3. _____
4. _____
5. _____

1-5	80	60	40	20	0

Solve each problem.

1)

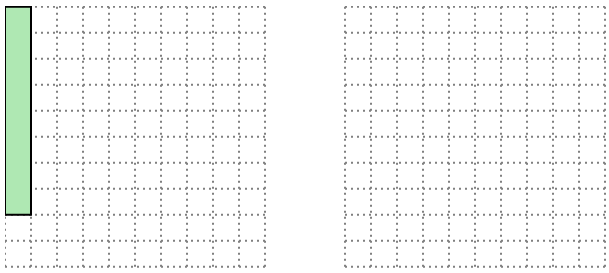

The rectangle below has the dimensions 1×8. Create a rectangle with the same area, but a different perimeter.

2×4

2)

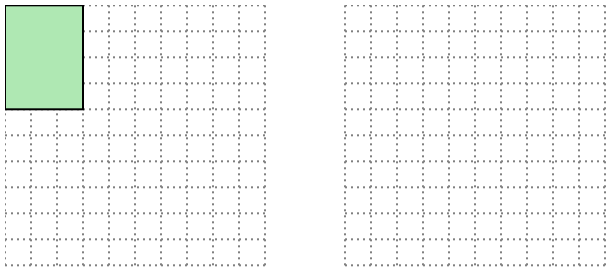

The rectangle below has the dimensions 3×4. Create a rectangle with the same area, but a different perimeter.

2×6

3)

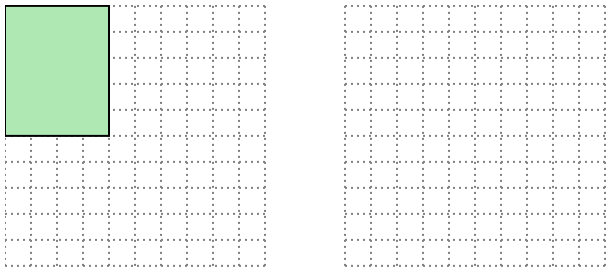

The rectangle below has the dimensions 4×5. Create a rectangle with the same area, but a different perimeter.

2×10

4)

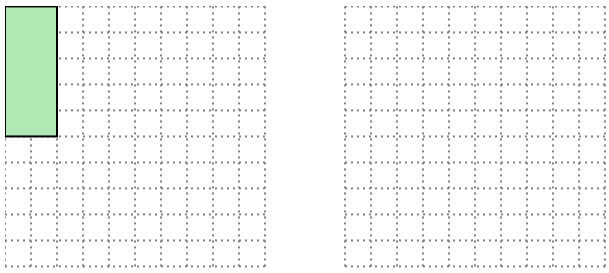

The rectangle below has the dimensions 2×5. Create a rectangle with the same area, but a different perimeter.

1×10

5)

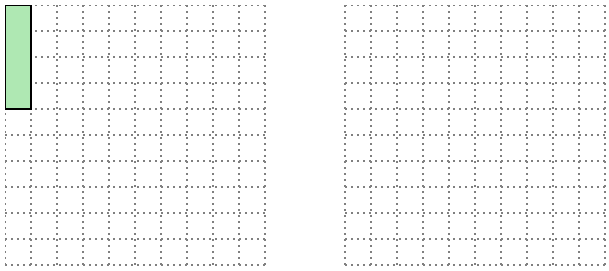

The rectangle below has the dimensions 1×4. Create a rectangle with the same area, but a different perimeter.

2×2

Answers

1. 2×4
2. 2×6
3. 2×10
4. 1×10
5. 2×2

1-5	80	60	40	20	0